Frog Pond Mapping Coordinates

Created by Deirdre Smith of JDaniel4's Mom

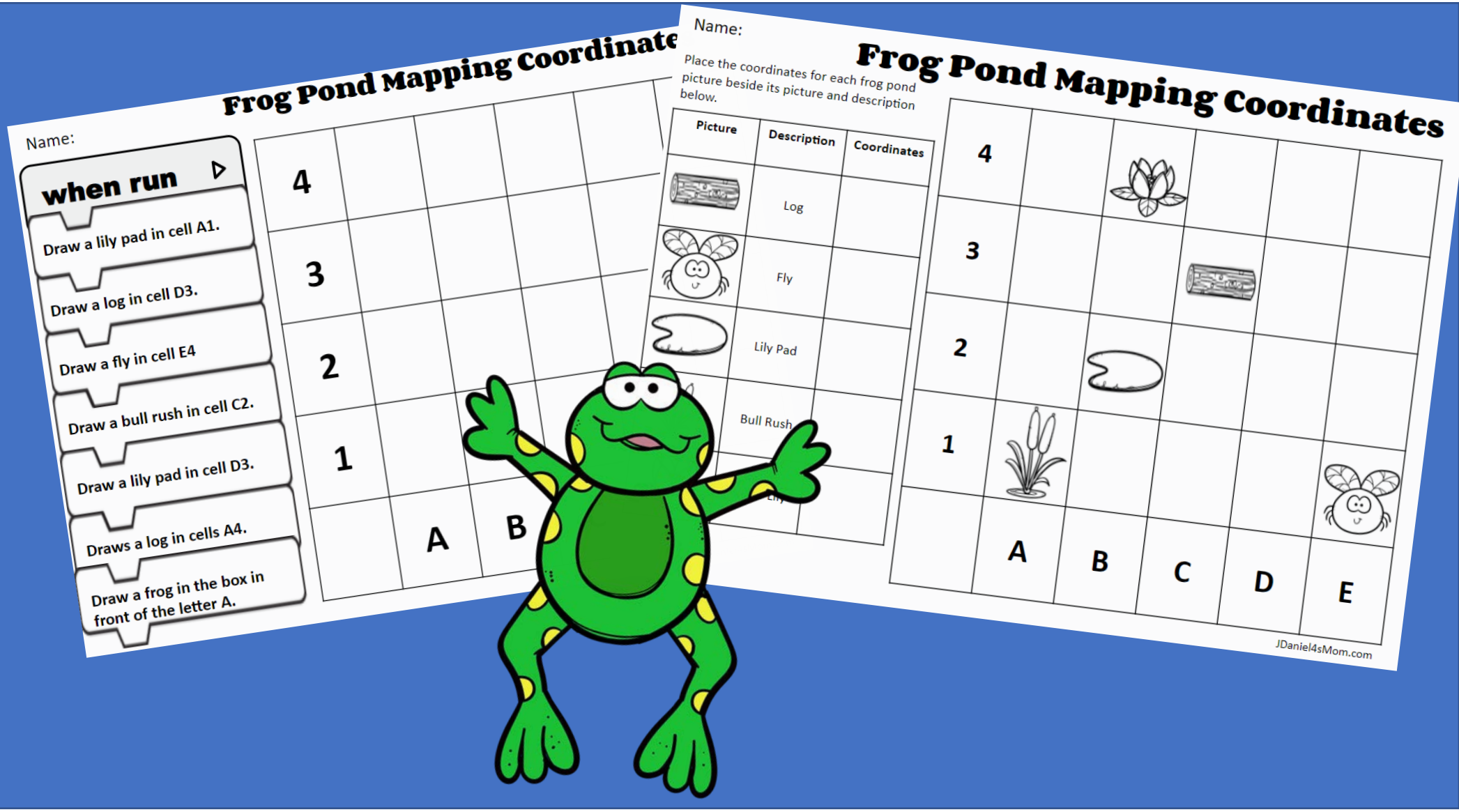

Terms of Use: Remember that all of my worksheets are for personal use. You cannot claim these worksheets or sell them as your own. All the worksheets are the property of JDaniel4sMom.com

Name:

Frog Pond Mapping Coordinates

when run ▷

- Draw a lily pad in cell A1.
- Draw a log in cell D3.
- Draw a fly in cell E4
- Draw a bull rush in cell C2.
- Draw a lily pad in cell D3.
- Draws a log in cells A4.
- Draw a frog in the box in front of the letter A.

4					
3					
2					
1					
	A	B	C	D	E

Name:

Frog Pond Mapping Coordinates

when run ▷

- **Draw a lily in cell A1.**
- **Draw a log in cell E2.**
- **Draw a fly in cell E4.**
- **Draw a bull rush in cell C2.**
- **Draw a lily pad in cell D3.**
- **Draws a lily pad in A4.**
- **Draw a frog in the box in front of the letter A.**

4	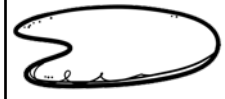				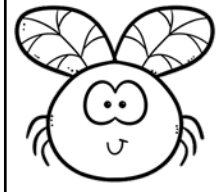
3				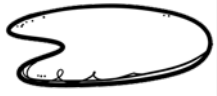	
2			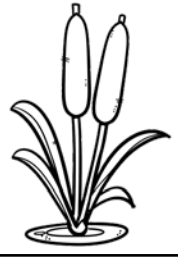		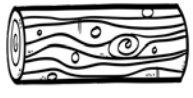
1	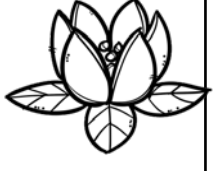				
	A	**B**	**C**	**D**	**E**

Answer Key

JDaniel4sMom.com

Name:

Frog Pond Mapping Coordinates

Place the coordinates for each frog pond picture beside its picture and description below.

Picture	Description	Coordinates
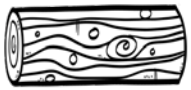	**Log**	
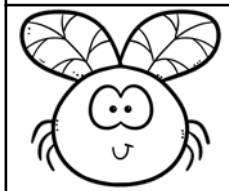	**Fly**	
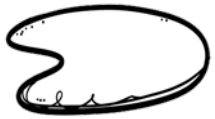	**Lily Pad**	
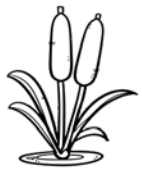	**Bull Rush**	
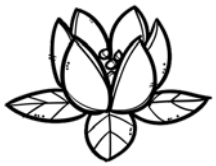	**Water Lily**	

4		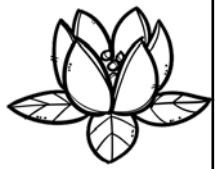			
3			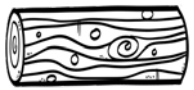		
2		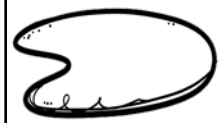			
1	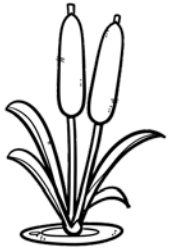				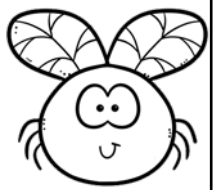
	A	**B**	**C**	**D**	**E**

Name:

Frog Pond Mapping Coordinates

Draw each of pond elements in a square on the map. Then write the coordinates for each of your pictures beside its picture and description. below.

Picture	Description	Coordinates
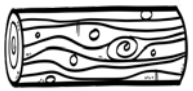	**Log**	
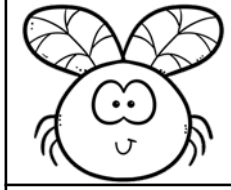	**Fly**	
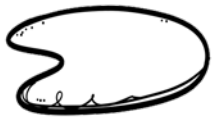	**Lily Pad**	
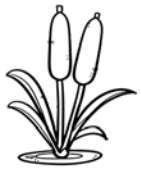	**Bull Rush**	
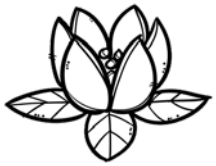	**Water Lily**	

4					
3					
2					
1					
	A	**B**	**C**	**D**	**E**

Name:

Frog Pond Mapping Coordinates

Draw pond elements in squares on the map. Then draw a smaller version of each element on the chart. Finally place the coordinates for each element beside its picture and description. below.

Picture	Description	Coordinates
	Log	
	Fly	
	Lily Pad	
	Bull Rush	
	Water Lily	

4					
3					
2					
1					
	A	B	C	D	E

Bull Rush

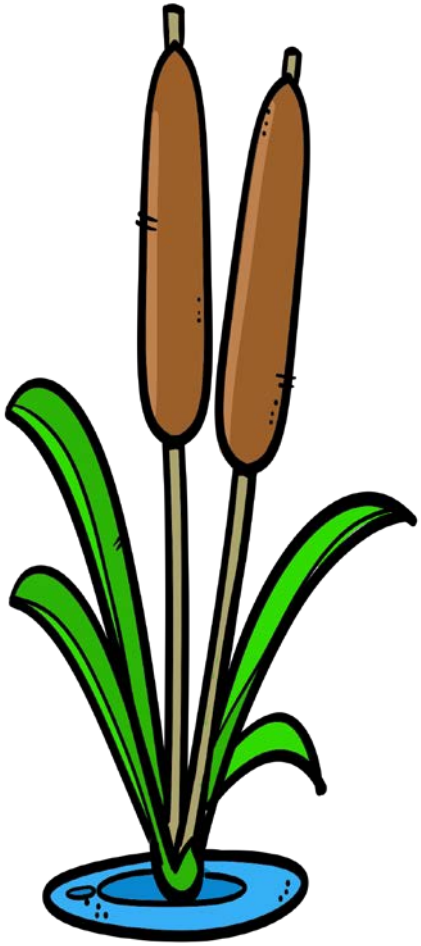

JDaniel4sMom.com

Fly

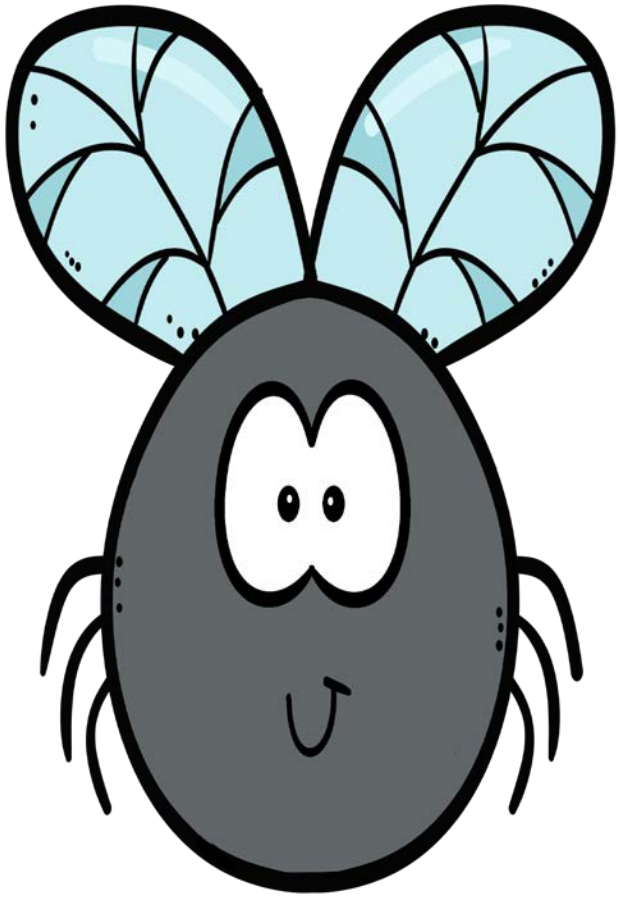

JDaniel4sMom.com

Lily Pad

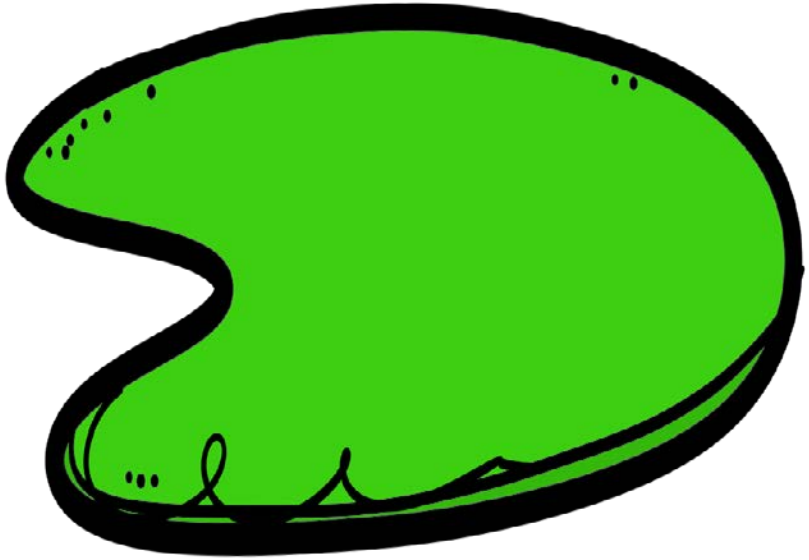

JDaniel4sMom.com

Log

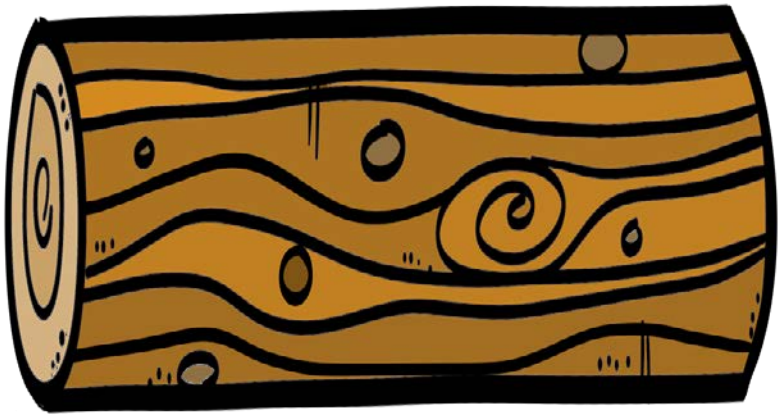

JDaniel4sMom.com

Water Lily

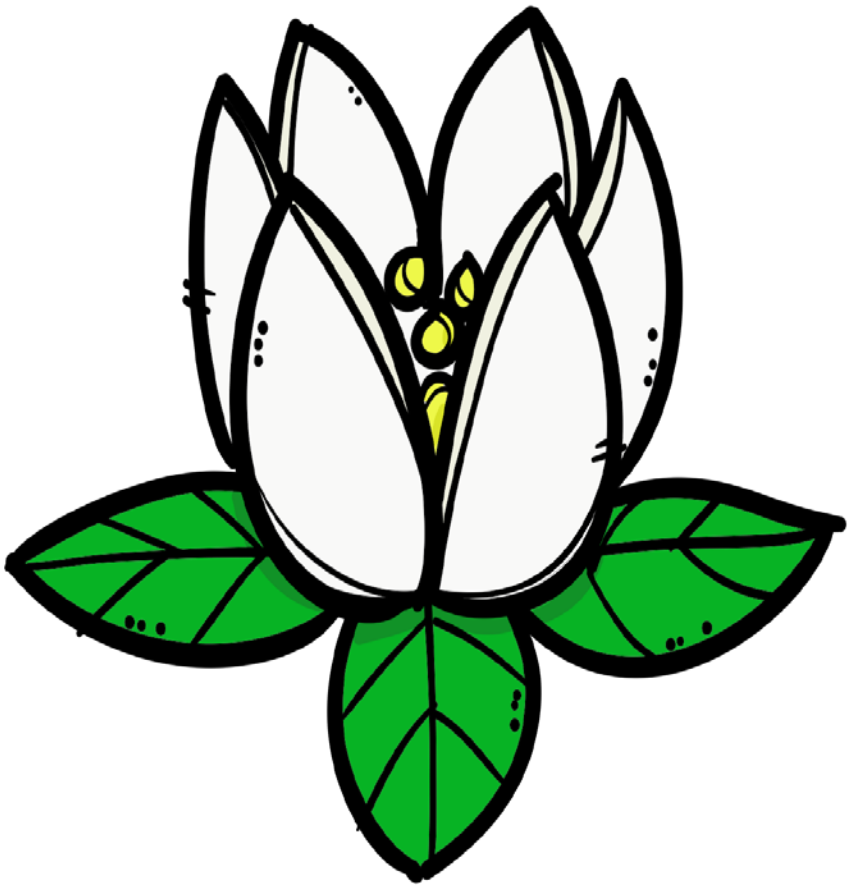

JDaniel4sMom.com

Bull Rush

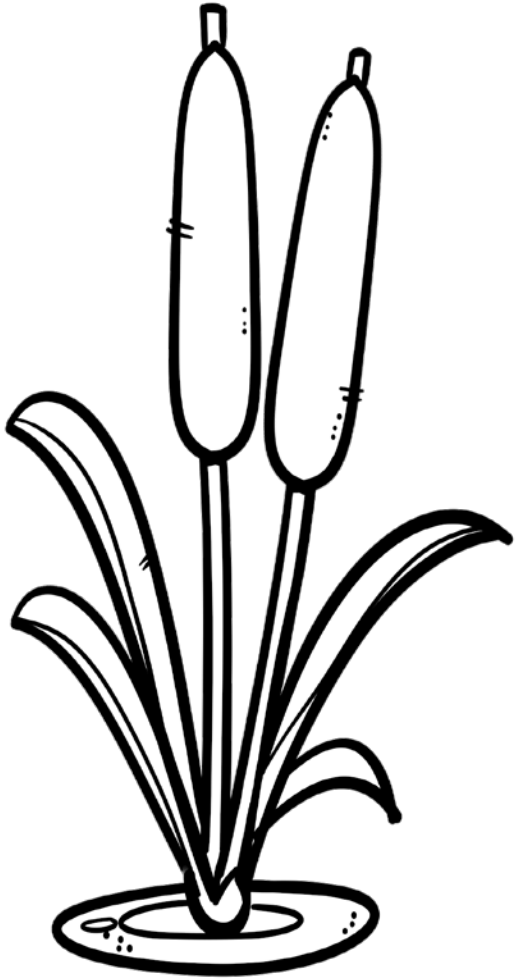

JDaniel4sMom.com

Fly

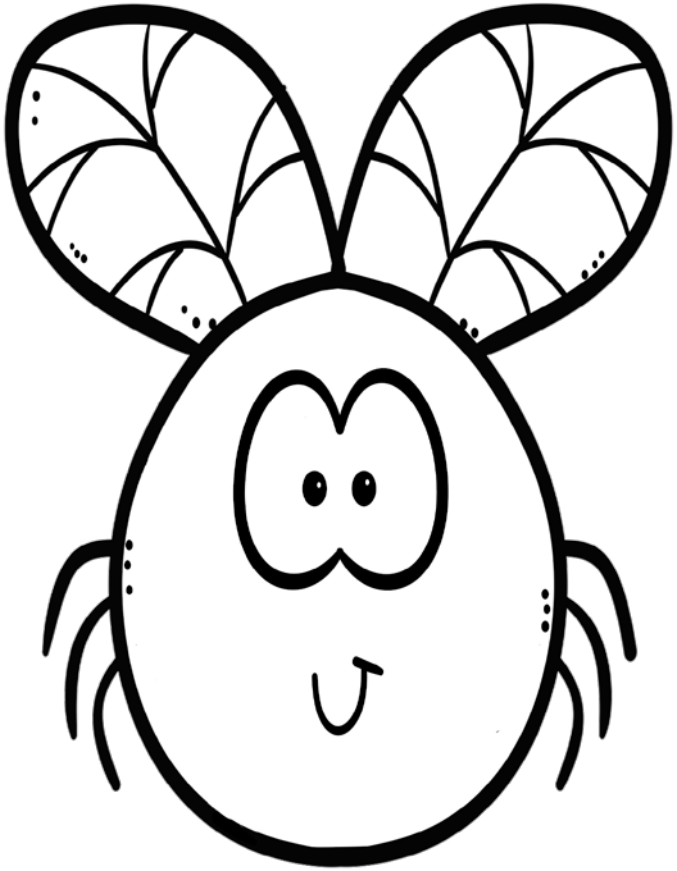

JDaniel4sMom.com

Lily Pad

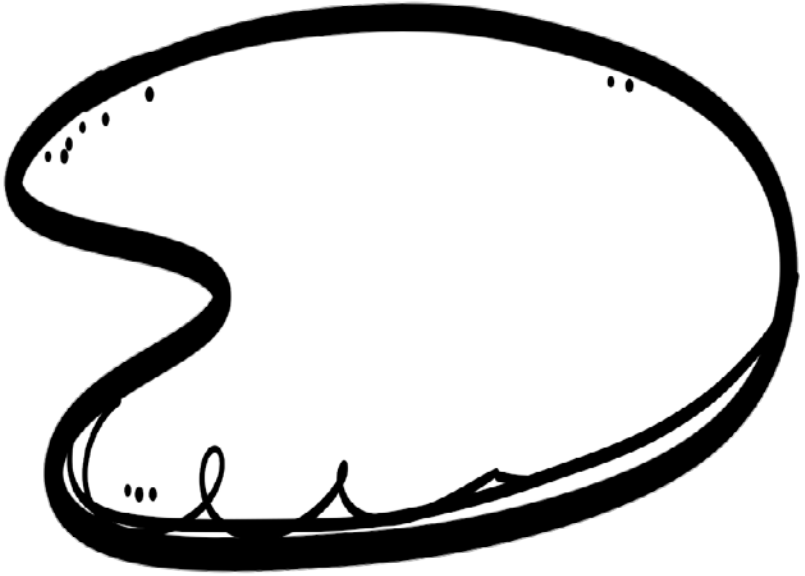

JDaniel4sMom.com

Log

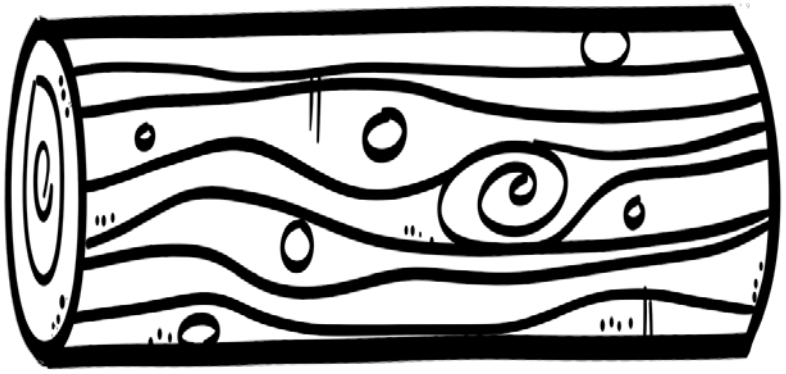

JDaniel4sMom.com

Water Lily

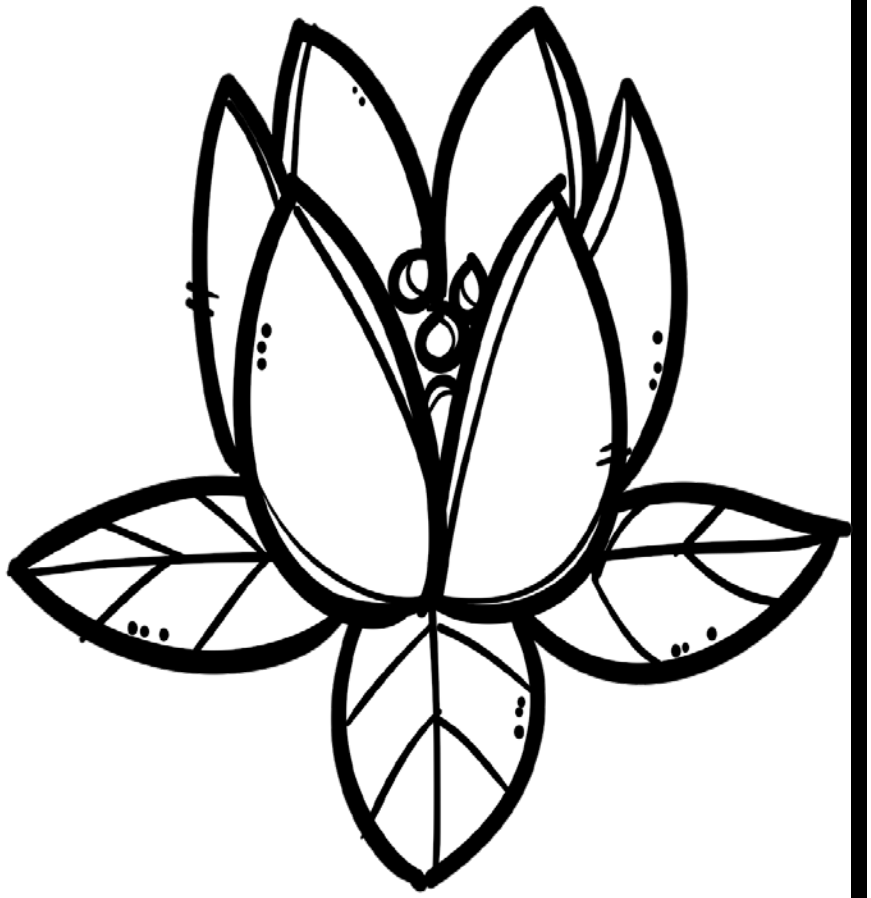

JDaniel4sMom.com

Thank you for downloading this set.
I hope your children enjoy this JDaniel4's Mom resource.

You will find updates on my latest tools on the following:

Instagram: https://www.instagram.com/jdaniel4smom
Facebook: https://www.facebook.com/jdaniel4smom/
Twitter: https://twitter.com/jdaniel4smom?lang=en
Pinterest: https://www.pinterest.com/jdaniel4smom

What is in the set?

- **1 Follow the Algorithm Coordinate Activity**
- **1 Follow the Algorithm Coordinate Activity Answer Key**
- **1 B/W Coordinate Map**
- **1 B/W Draw the Vegetable and Record the Coordinate Map**
- **1 B/W Draw the Vegetable on the Map, Record the Coordinate and Draw the Vegetable on the Key Map**
- **1 Set of B/W and Colored Frog Pond Object Flashcards**